Insectos

Veo, veo - Sumas hasta 10

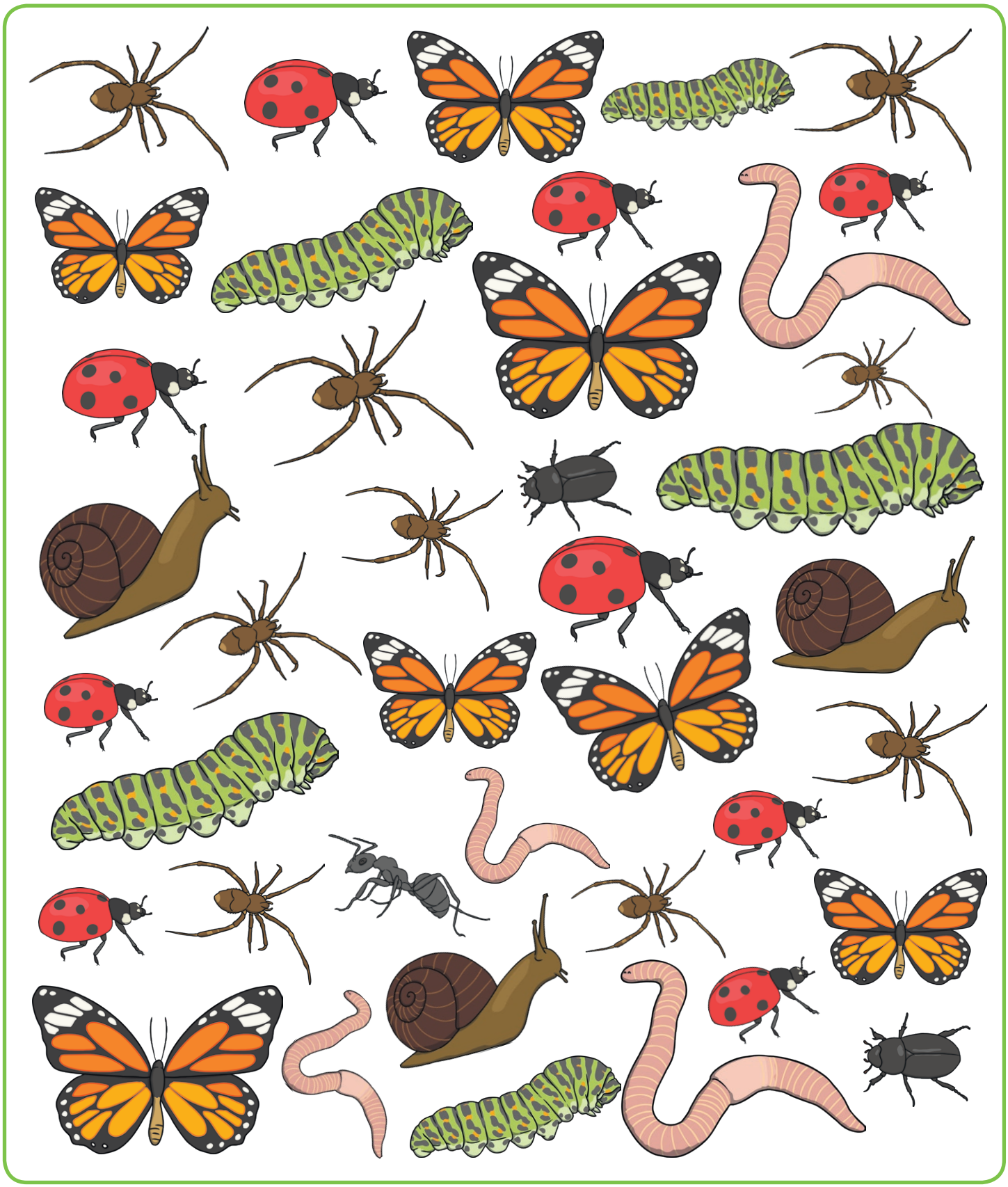

Veo, veo de Insectos - Sumas hasta 10

Cuenta el número de cada insecto de la página anterior, escribe la suma y resuelve la operación.

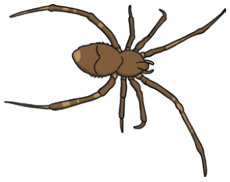 ☐ + 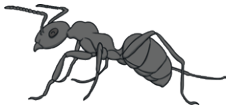 ☐ = ☐

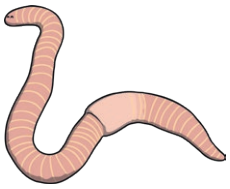 ☐ + 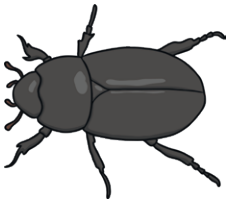 ☐ = ☐

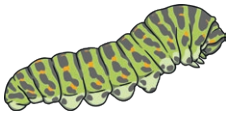 ☐ + 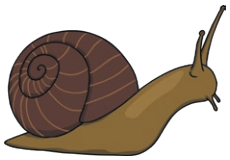 ☐ = ☐

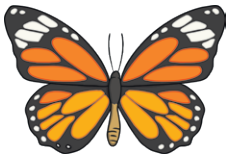 ☐ + 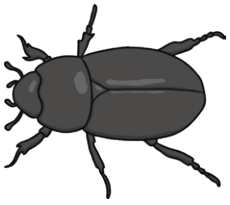 ☐ = ☐

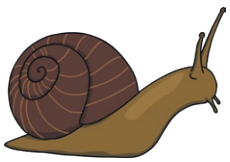 ☐ + 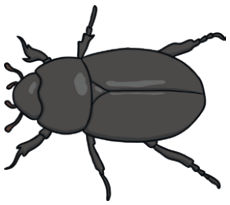 ☐ = ☐

Veo, veo de Insectos - Sumas hasta 10 Respuestas

Cuenta el número de cada insecto de la página anterior, escribe la suma y resuelve la operación.

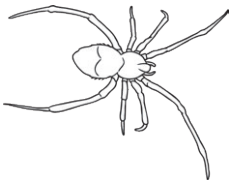

9 + 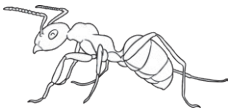 1 = 10

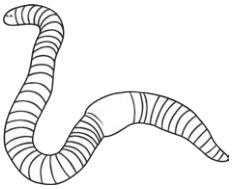

4 + 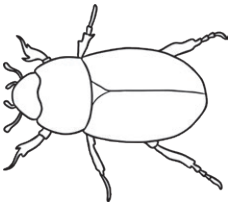 2 = 6

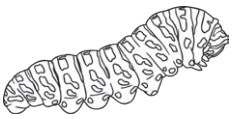

5 + 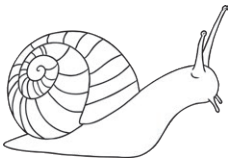 3 = 8

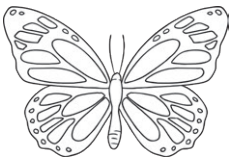

7 + 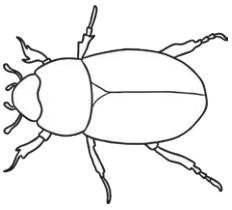 2 = 9

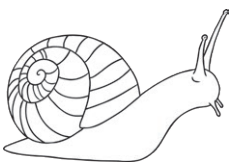

3 + 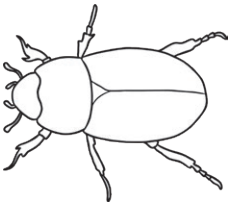 2 = 5